CAT4 PREP

CAT4 Level Y Sample Questions

This set of practice questions has been meticulously crafted to help both you and your child in gaining a comprehensive understanding of the CAT4 Level Y test.

Detailed explanations and answers for each question can be found conveniently at the bottom of each question.

For those in need of a thorough CAT4 Level Y preparation, I highly recommend this one.

You can read my article about everything you need to know about the CAT4 Test.

If you find any error in the document, please report it here. I do my best to provide free and quality content; your feedback helps me keep this content relevant and accurate for everyone.

All rights reserved to https://cat4-prep.com | Get more CAT4 Sample Questions Here

Report a mistake

Words sample questions

Choose the word that belongs in the same group as the first three words.

Question:

`keyboard | mouse | monitor`

Options:

A. Lamp B. Printer C. Bicycle D. Desk E. Spoon

Correct Answer: Printer
Step-by-Step Guide: Keyboard, mouse, and monitor are all computer-related devices (peripherals) used with a computer.

Looking at the options:

- Printer (B) is also a device that connects to a computer. This is the correct choice.
- Lamp (A), bicycle (C), desk (D), and spoon (E) are not typical computer devices or peripherals.

Question:

`guitar | piano | violin`

Options:

A. Trumpet B. Microphone C. Bow D. Drumstick E. Chair

Correct Answer: Trumpet.
Step-by-Step Guide: Guitar, piano, and violin are all musical instruments.

- Trumpet (A) is another musical instrument. This is the correct answer.
- Microphone (B) is audio equipment, not an instrument itself.
- Bow (C) is an accessory used to play the violin, not an instrument.
- Drumstick (D) is used to play the drums, but it is not an instrument itself.
- Chair (E) is furniture, not a musical instrument.

All rights reserved to https://cat4-prep.com | Get more CAT4 Sample Questions Here

Report a mistake

Numbers sample questions

What number comes next in the series?

`5, 10, 20, 40, 80, ?`

Possible answers:
A. 120
B. 100
C. 160
D. 140
E. 200

Correct answer: C. 160

Explanation:
In this series, each number is **twice** the previous number.

5 × 2 = 10

10 × 2 = 20

20 × 2 = 40

40 × 2 = 80

The next number in the series is:
80 × 2 = **160**.

Answer C (160) is the correct answer.

What number comes next in the series?

`100, 95, 90, 85, 80, ?`

Possible answers:
A. 75
B. 70
C. 78
D. 77
E. 65

Correct answer: A. 75

Explanation:
In this series, each number **decreases by 5** from the previous number.

All rights reserved to https://cat4-prep.com | Get more CAT4 Sample Questions Here

Report a mistake

100 − 5 = 95

95 − 5 = 90

90 − 5 = 85

85 − 5 = 80

The next number in the series is:
80 − 5 = **75**.

Answer A (75) is the correct answer.

Shapes sample questions

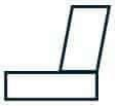

Choose the answer choice that contains the given shape. The shape must keep its size and orientation.

Shape:

Options:

A 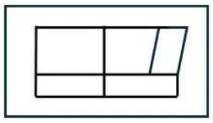 B 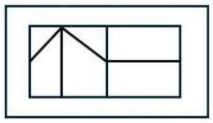 C 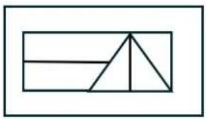 D 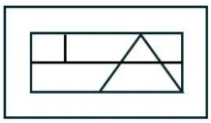

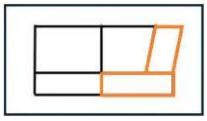

Solution: A

All rights reserved to https://cat4-prep.com | Get more CAT4 Sample Questions Here

Report a mistake

Choose the answer choice that contains the given shape. The shape must keep its size and orientation.

Shape:

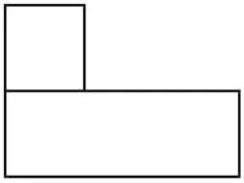

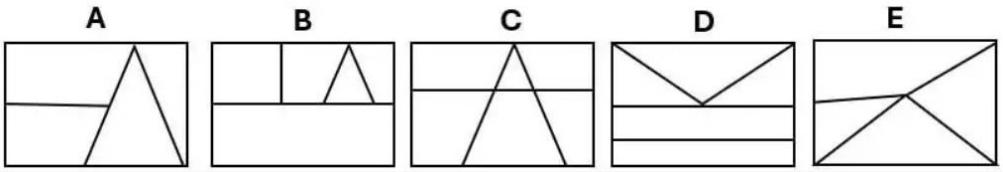

Answer:

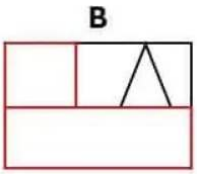

All rights reserved to https://cat4-prep.com | Get more CAT4 Sample Questions Here

Report a mistake

Figures sample questions

Choose the option that matches the common characteristic of the three images above.

Question:

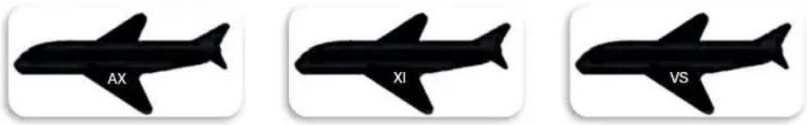

Options:

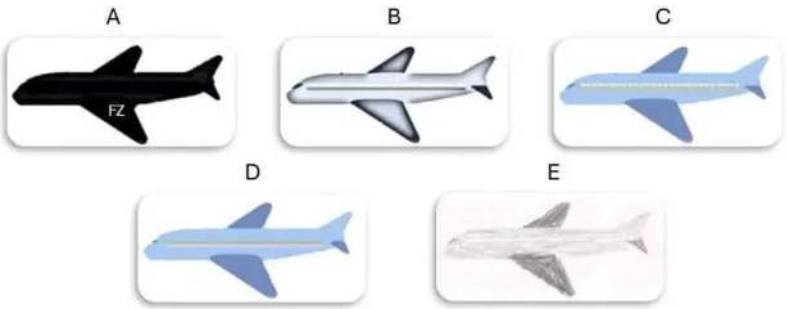

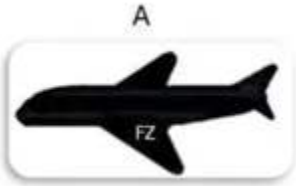

Answer: All the airplanes are black with white markings on their wings. The only option that shares these same characteristics is Option A.

All rights reserved to https://cat4-prep.com | Get more CAT4 Sample Questions Here

Report a mistake

CAT4 PREP

Question:

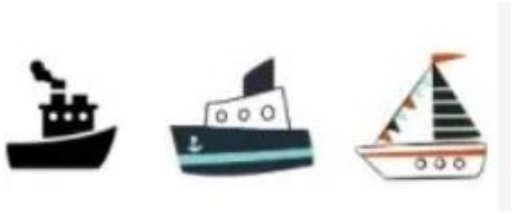

Options:

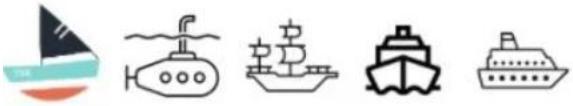

A B C D E

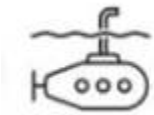

Answer: All objects share the same characteristic of having 3 windows. The submarine in option **B** is the only figure to share those characteristics.

Conclusion

I hope you've found the free sample questions provided here valuable. Suppose you're searching for a more powerful resource to help you conquer the CAT4 challenge and reach a new academic height. In that case, this British-flavored, child-friendly website is here to lead you through the maze of questions, making the learning experience enjoyable engaging and effective!

Click here to get more sample questions.

All rights reserved to https://cat4-prep.com | Get more CAT4 Sample Questions Here

Report a mistake